2nd Class Home Learning Activities Monday 27th April – Friday 1st May					
Objectives to cover	**Monday 27th April**	**Tuesday 28th April**	**Wednesday 29th April**	**Thursday 30th April**	**Friday 1st May**
Maths	Mental Maths- Roll a sum. See if you can do the sum in your head. If you can, colour in the star. Activity Sheet provided. (If you don't have a dice use an online version).	Look through this PowerPoint and listen to the voice over. It's explaining what area is. Complete the activities on area (attached below). There are TWO challenges.	Use the squared paper provided to create a poster, showing what you know about area-like this: 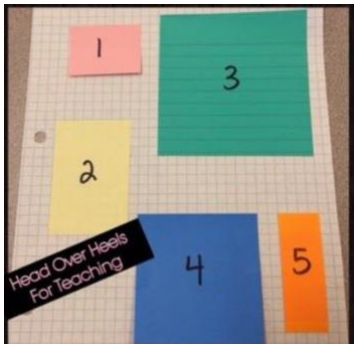 Write the area in each coloured square or rectangle that you draw.	Use lego to create different squares and rectangles. Count the dots on the lego to find out the area. Write the area on a piece of paper beside it. 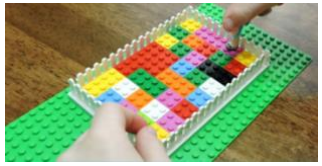 Take pictures and send them to your teacher. *OR complete a Mangahigh Maths task if you don't have any lego.*	Use this game: https://www.brainpop.com/games/areabuilder/ Try to build the area that it asks you to.
English *To read, draft and write a poem. *To understand what a noun is.	Read 'We have a Little Garden' Poem (attached below). Write about how it makes you feel on the sheet provided.	Read 'We have a Little Garden' Poem (attached below) again. Design your own dream garden inspired by the poem.	Practice spelling the word 'another' and 'animals' using the sheets provided. Write two of your best sentences using these words- make sure you use adjectives.	Nouns are people, places and things. Look around the room and write down as many nouns as you can. (Activity Sheet provided).	Neat Nouns- cut and paste the nouns to put them under the correct headings (people, places or things). (activity sheet attached).

Other	**PE:** Choose 3 Go Noodle activities to complete: https://family.gonoodle.com/	**History:** Look at the two photos of O' Connell street (attached below). One is very old and one is very new. Can you find 5 differences between the old photo and the new photo? What has changed over the years? Think about transport, buildings, statues and people.	**Gaeilge:** An Aimsir Use the worksheet below. Read the sentence and then draw the correct type of weather into the box.	**History:** Interview someone in your family (mum, dad, grandparent). Ask them to tell you some differences about life when they were a child and life now. You could ask them about technology, clothes, games or buildings. Write down 5 things you learned during the interview.	**Art:** Watch this Art Hub video and follow the step by step instructions to draw your own Health Hero: https://youtu.be/xMXJtiaNTac
Daily Optional Extra Workbooks Activities	15 mins daily reading Maths Challenge 24 Just Handwriting p. 42 Spellbound p. 54, ex 1	15 mins daily reading Maths Challenge 25 Just Handwriting p. 43 Spellbound p. 54, ex 2	15 mins daily reading Maths Challenge 26 Just Handwriting p. 44 Spellbound p. 55, ex 3	15 mins daily reading Maths Challenge 27 Spellbound p. 55, ex 4	*Friday spelling test* Choose any 10 words your child has been practising this week and ask them to write them in the back of their book on p. 78 in the column that says Week 26

English - Monday 27th April

@múinteoirgrace

We Have a Little Garden

by Beatrix Potter

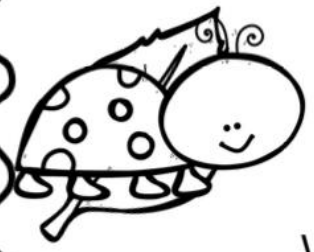

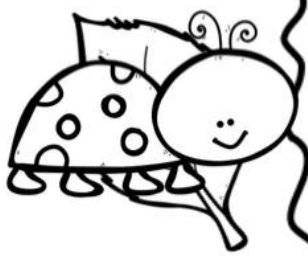

We have a little garden,
A garden of our own,
And every day we water there
The seeds that we have sown.

We love our little garden,
And tend it with such care,
You will not find a faced leaf
Or blighted blossom there.

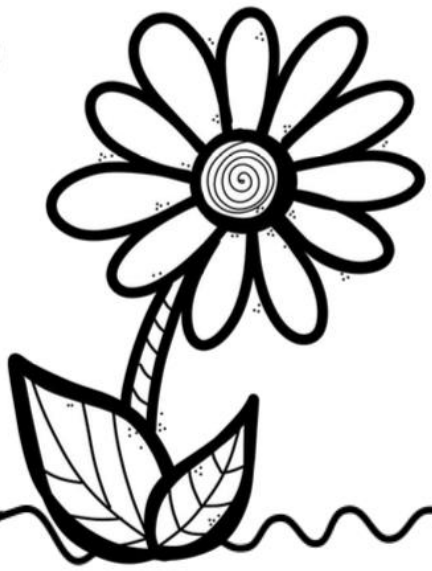

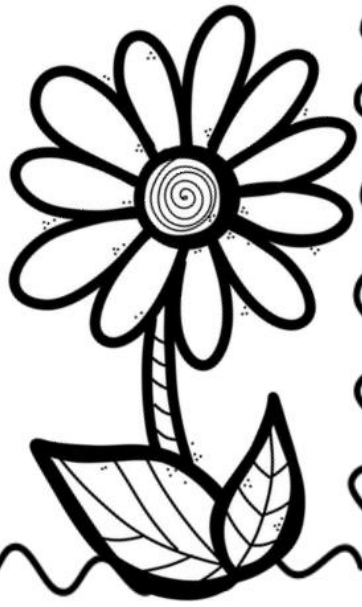

English- Monday

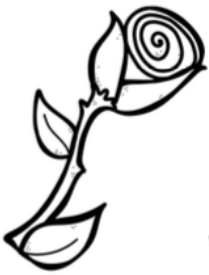

We Have a Little Garden

by Beatrix Potter

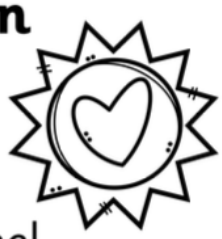

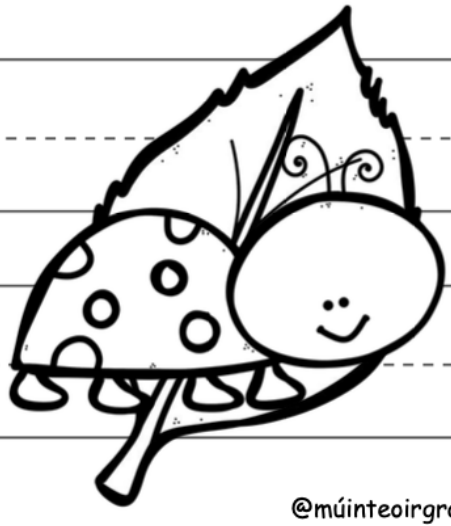

Did you enjoy this poem?
Write about how it makes you feel.

@múinteoirgrace

English- Tuesday

@múinteoirgrace

My Dream Garden

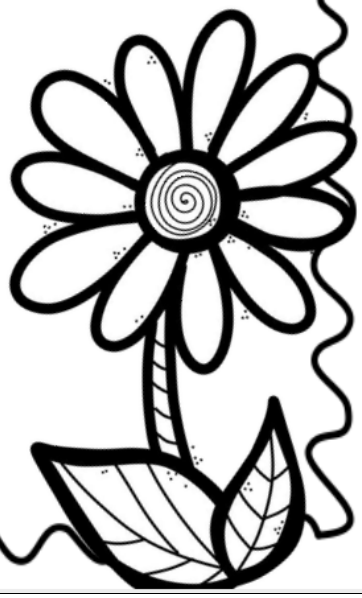

Design your dream garden inspired by the poem
We Have a Little Garden by Beatrix Potter

English- Wednesday

@múinteoirgrace

another

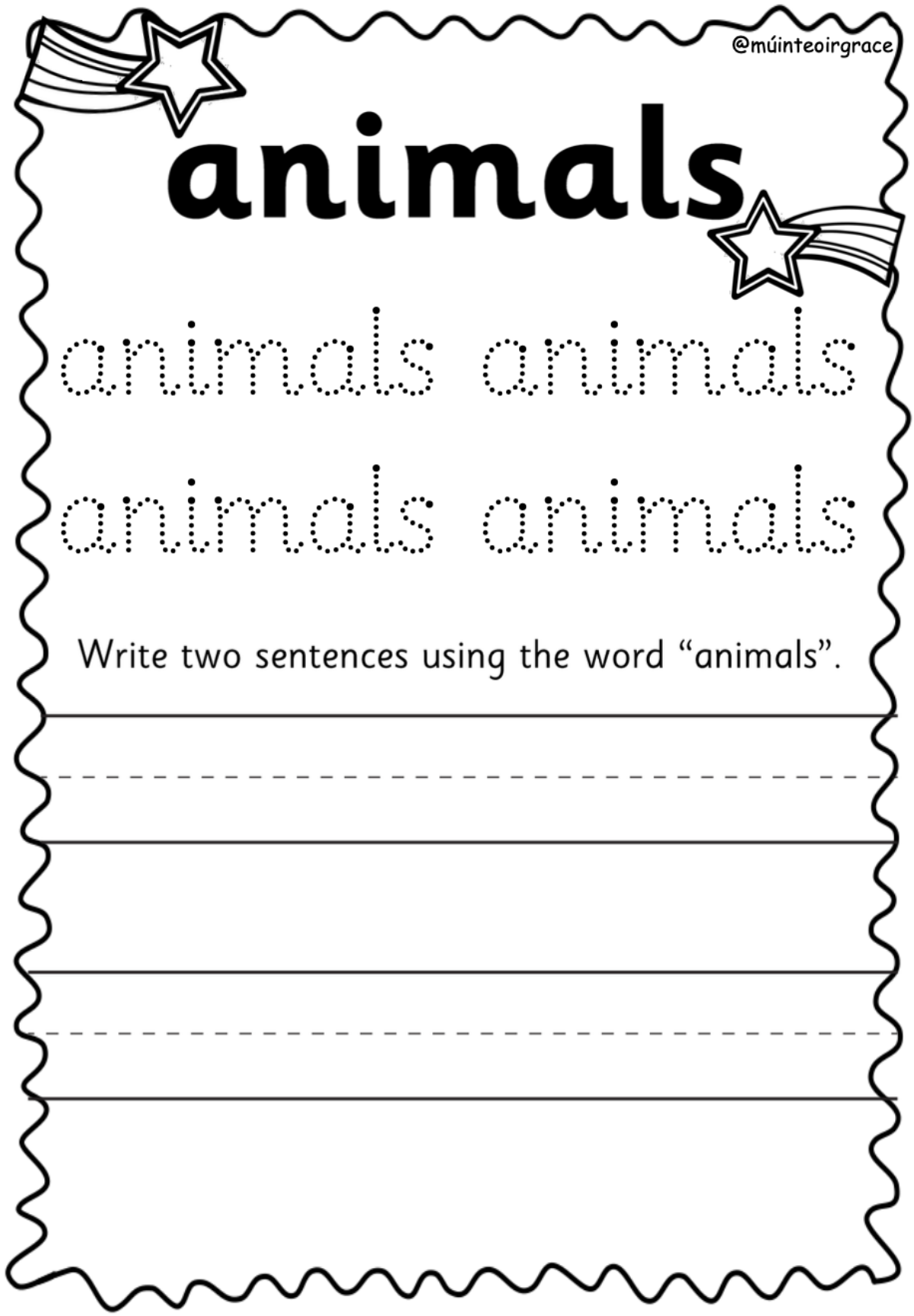

another another

another another

Write two sentences using the word “another”.

English- Wednesday

English- Thursday

Nouns

A noun is a special type of word in the English language. Every language in the world has nouns but they are not always used in the same way. A noun can be singular or plural. Nouns are usually the name of something such as

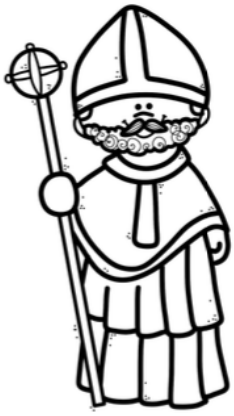

people

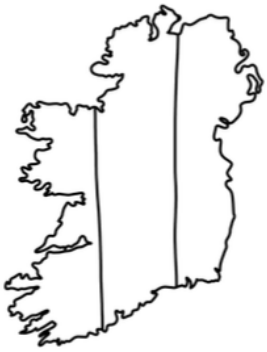

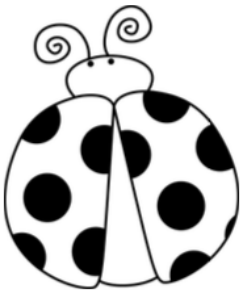

places

things

@múinteoirgrace

English- Thursday

Read the Room
Nouns

Look around the room you are in and write down as many nouns as you can.

@múinteoirgrace

English- Friday

Neat Nouns Cut and Paste

Oh no! These nouns have been mixed up! Cut them out and sort them into their groups on the next page!

Ireland	chicken
tin whistle	Wexford
Taylor Swift	China
poster	ice-cream
One Direction	grass
books	football

múinteoirgrace

English Friday

Neat Nouns Cut and Paste

Put the nouns into their correct place.

people

places

things

múinteoirgrace

Maths- Monday

@múinteoirgrace

Roll a Sum

Roll a dice, get a number and see if you can work out the sum in your head. If you can colour in the star.

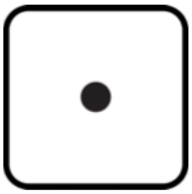

11+6

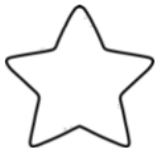

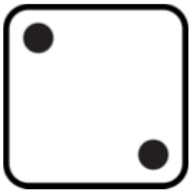

16+3

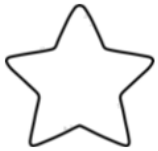

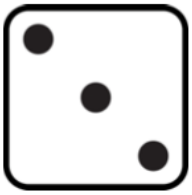

19+20

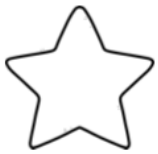

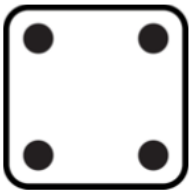

10+40

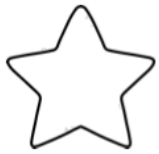

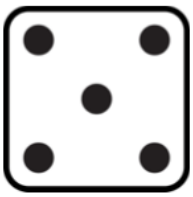

12+9

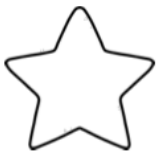

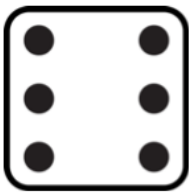

13+11

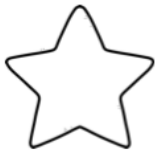

Maths- Tuesday- Challenge 1

Calculate the Area

What is the area of these shapes in cm^2?

1.

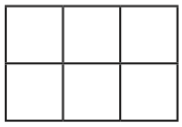

2.

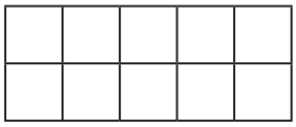

3.

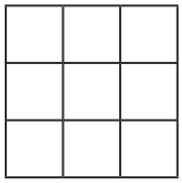

4.

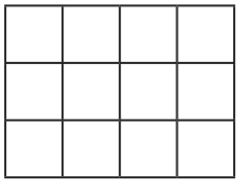

5.

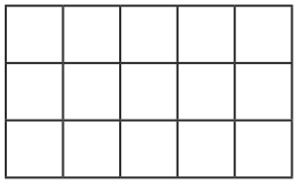

6.

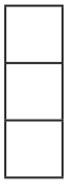

7.

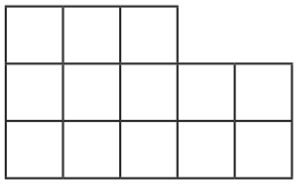

8.

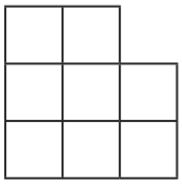

Maths- Tuesday- Challenge 2

Calculate the Area

What is the area of these shapes in cm^2?

1. 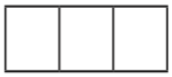

2. 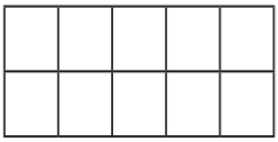

3. 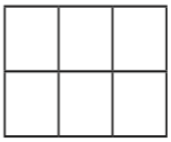

4. 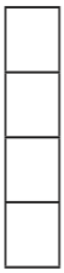

5. 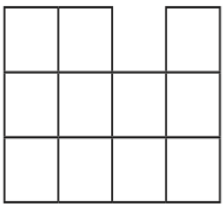

6. 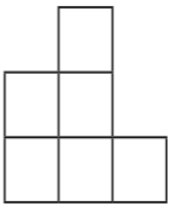

7. 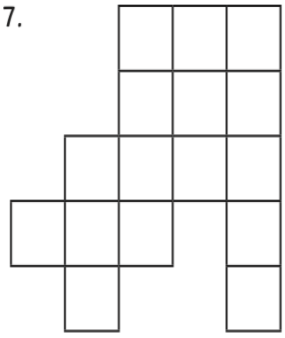

8. 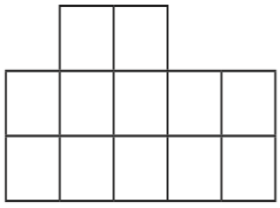

9. 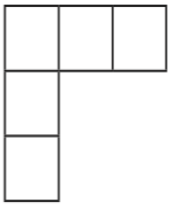

10. 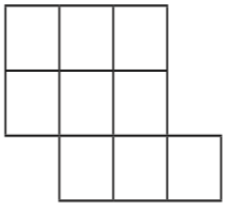

11. 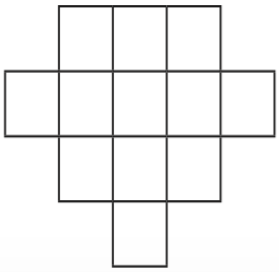

Maths- Wednesday

Tuesday - History

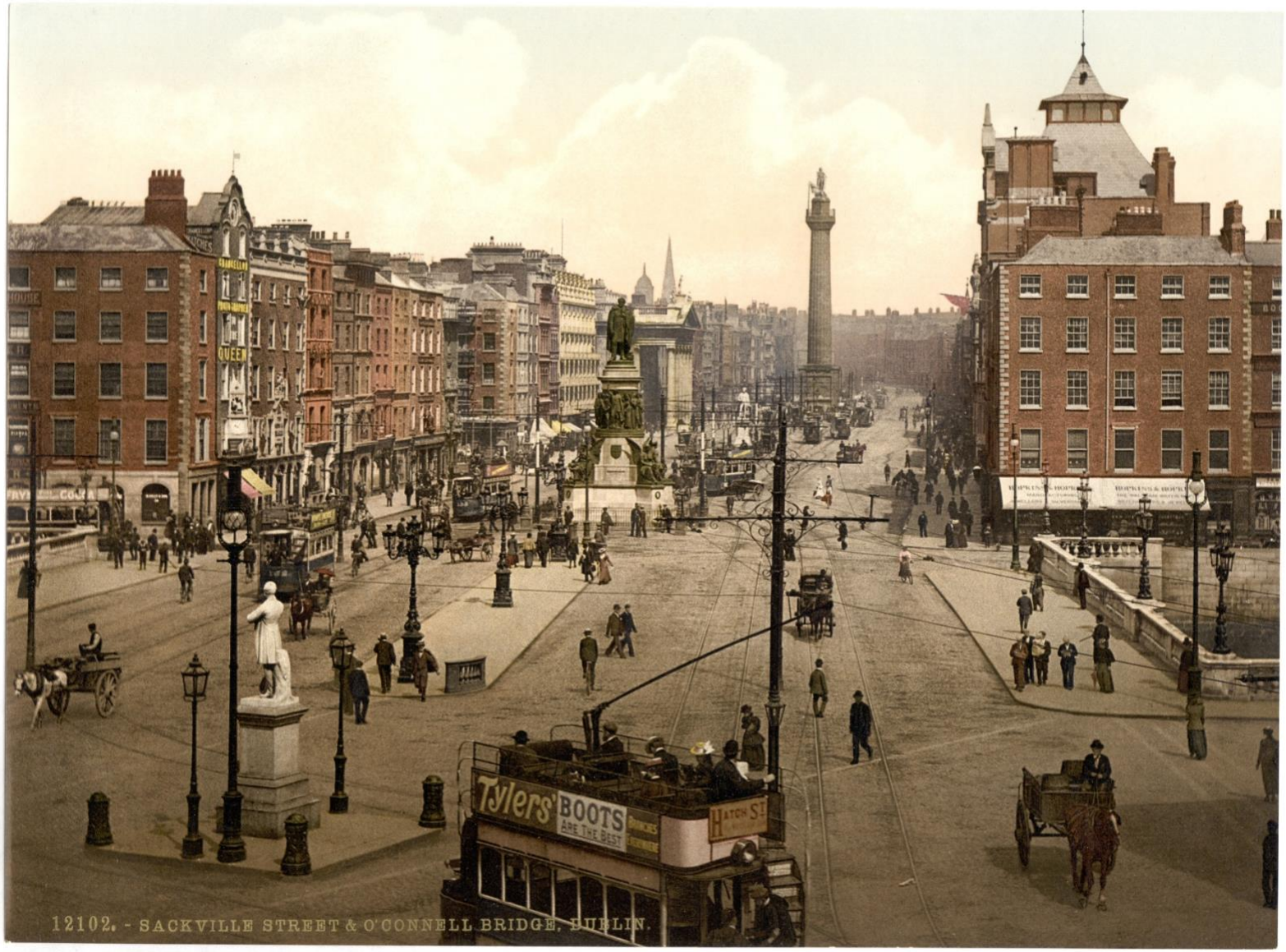

Old photo of O' Connell St

Tuesday – History

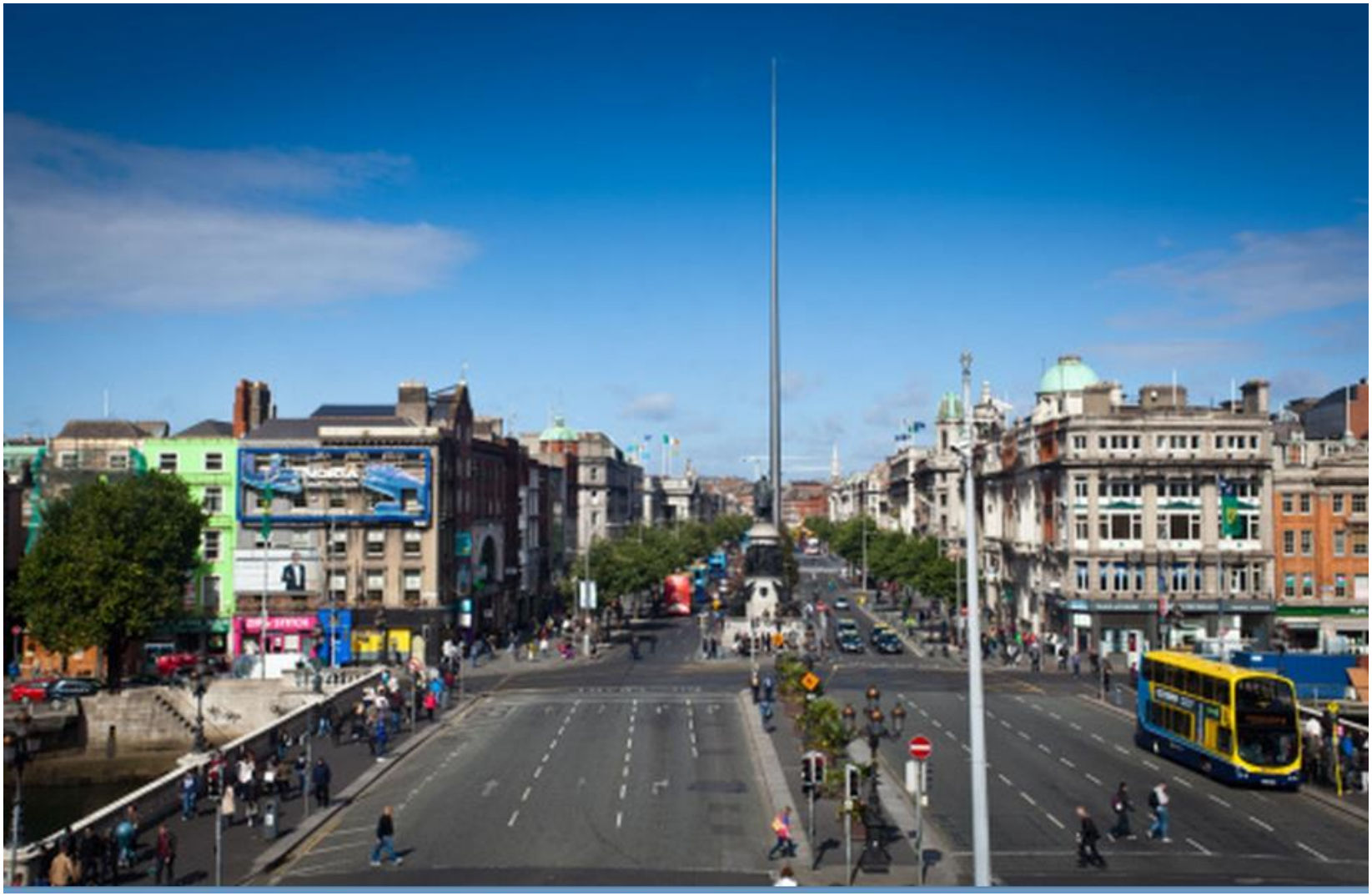

New photo of O' Connell St

Wednesday- Gaeilge

Tarraing an aimsir

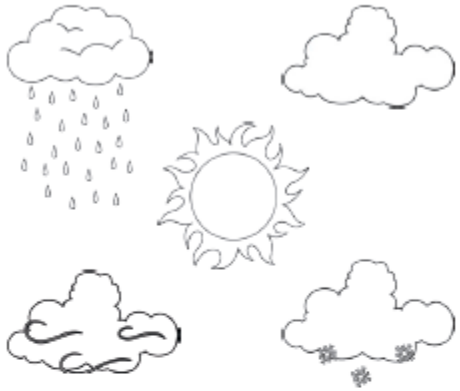

1.

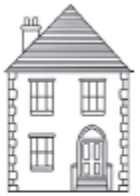

Inniu tá sé grianmhar.

2.

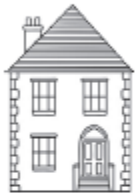

Inné bhí sé gaofar.

3.

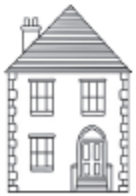

Inniu tá sé scamallach.

4.

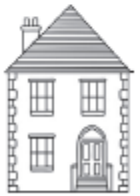

Inniu tá sé ag cur báistí.

5.

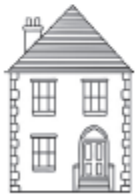

Inniu tá sé ag cur sneachta.

twinkl

visit twinkl.ie